Minutes Past the Hour

I can tell and write the time in minutes past the hour.

1) Underneath each clock, write the time shown.

a)

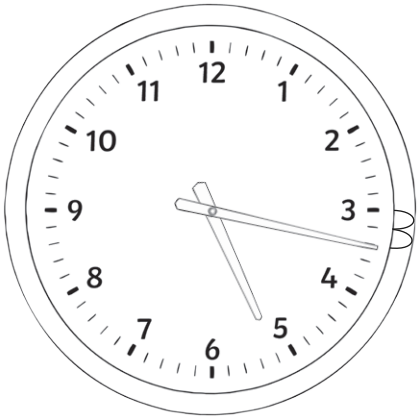

b)

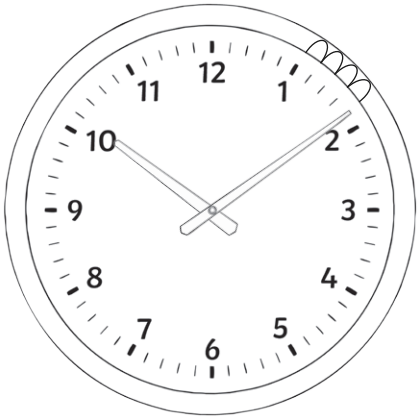

c)

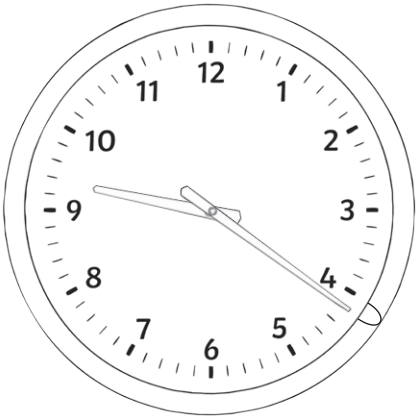

d)

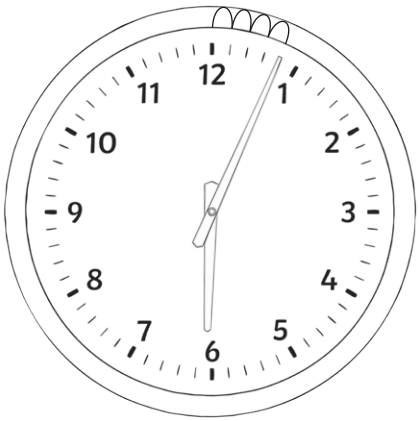

e)

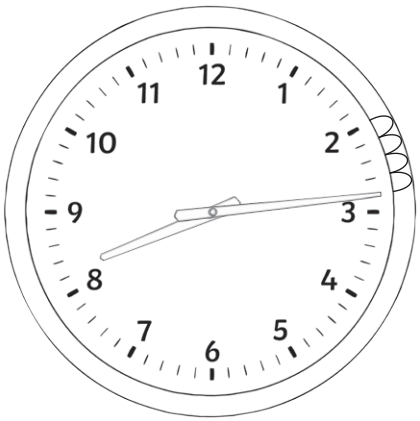

f)

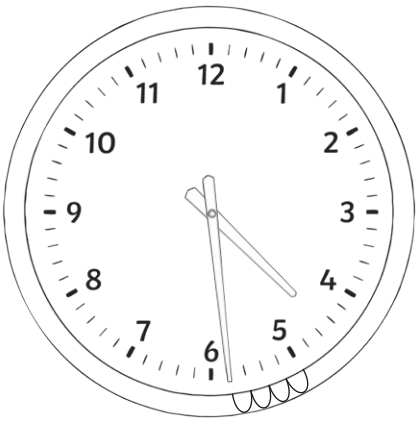

g)

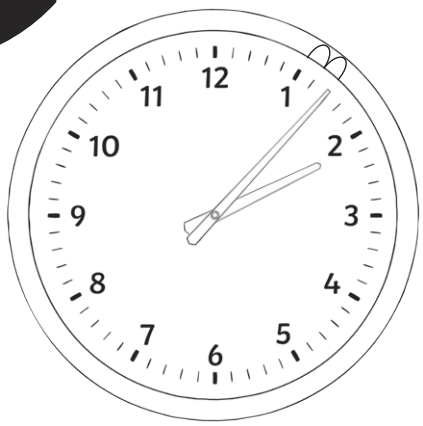

h)

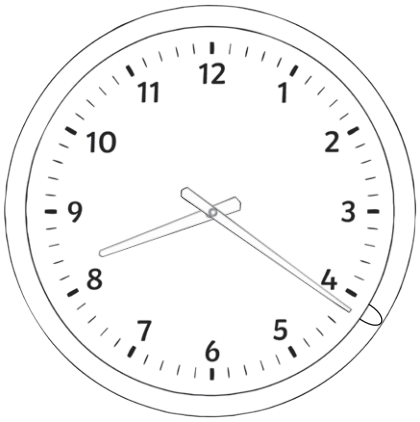

2) Use a ruler to draw hands on the clock faces to show these times:

a)

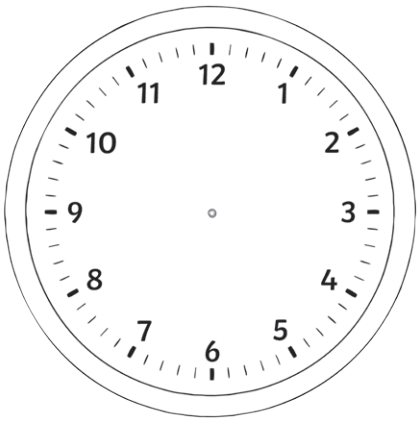

17 minutes past 7

b)

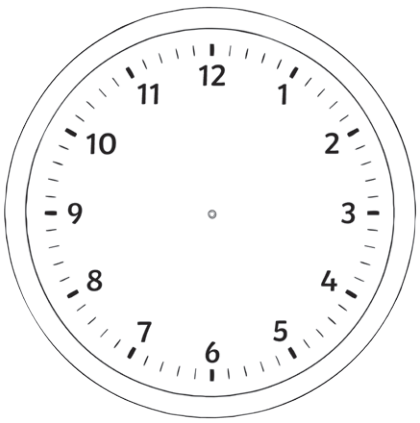

24 minutes past 3

c)

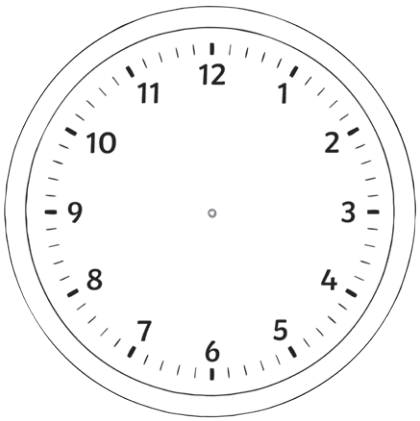

22 minutes past 9

d)

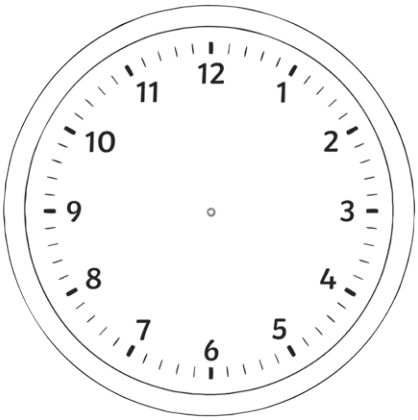

13 minutes past 7

Minutes Past the Hour **Answers**

Question	Answer
1.	Underneath each clock, write the time shown.
a.	***17 minutes past 5***
b.	***9 minutes past 10***
c.	***21 minutes past 9***
d.	***4 minutes past 6***
e.	***14 minutes past 8***
f.	***29 minutes past 4***
g.	***7 minutes past 2***
h.	***21 minutes past 8***
2.	Use a ruler to draw hands on the clock faces to show these times:

a. 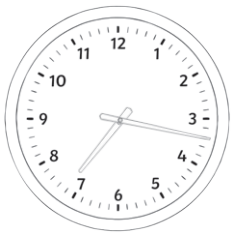	b. 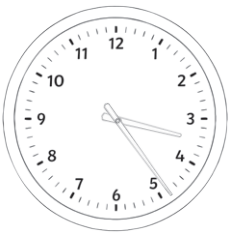
c. 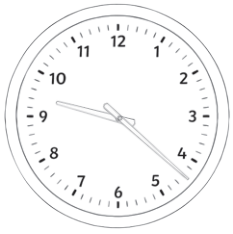	d. 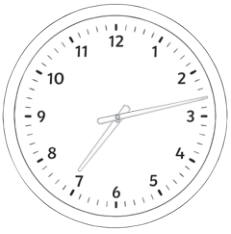

Minutes Past the Hour

I can tell and write the time in minutes past the hour.

1) Underneath each clock, write the time shown.

a)

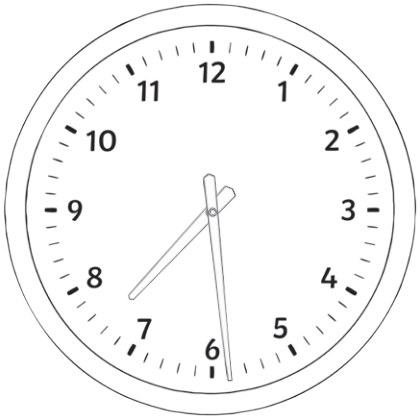

b)

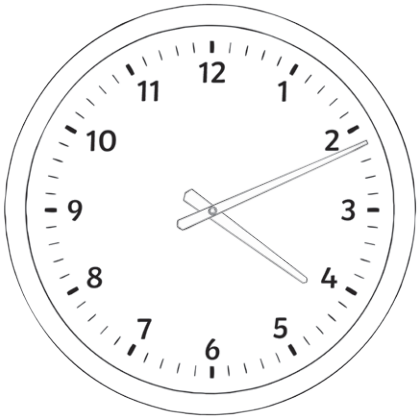

c)

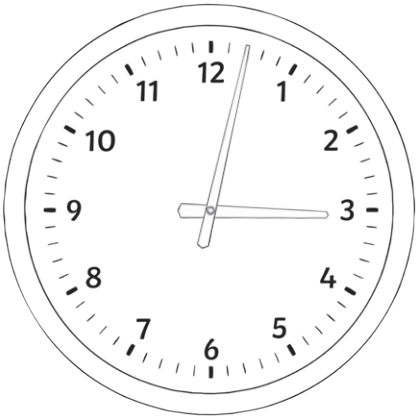

d)

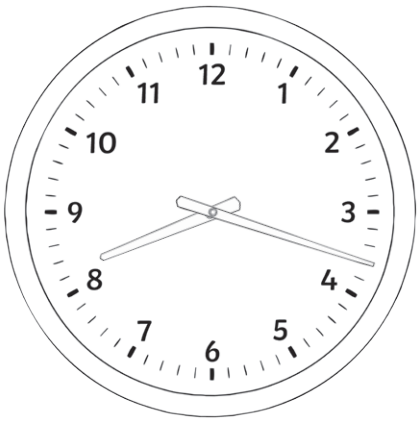

e)

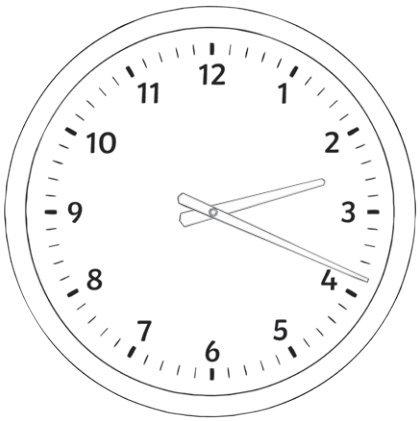

f)

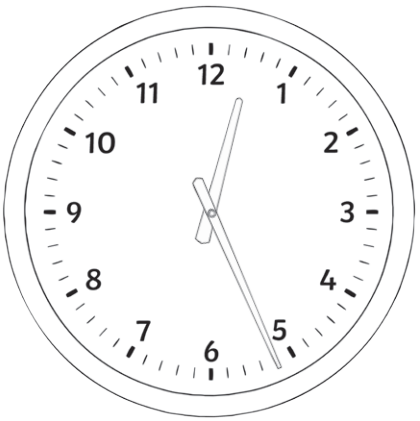

g)

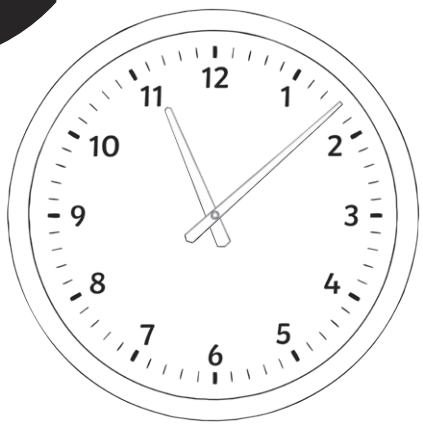

h)

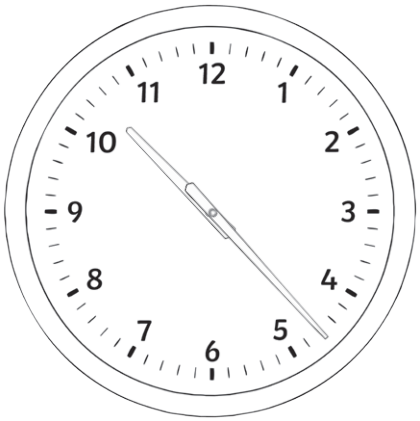

2) Use a ruler to draw hands on the clock faces to show these times:

a)

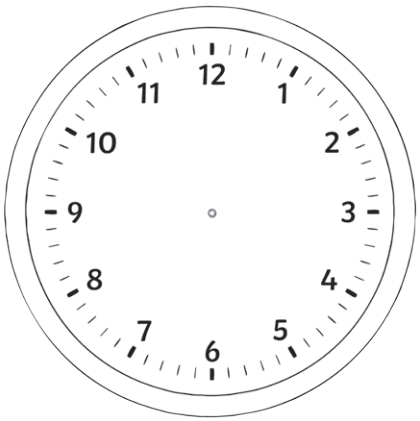

24 minutes past 4

b)

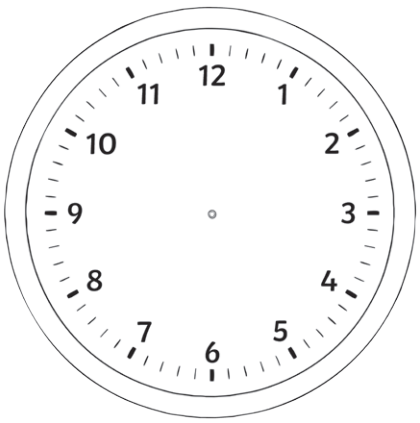

13 minutes past 8

c)

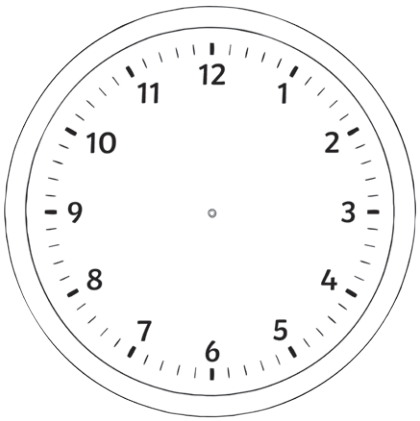

11 minutes past 7

d)

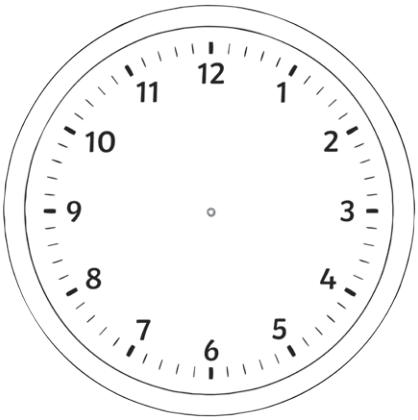

Minutes Past the Hour **Answers**

Question	Answer
1.	Underneath each clock, write the time shown.
a.	***29 minutes past 7***
b.	***11 minutes past 4***
c.	***2 minutes past 3***
d.	***18 minutes past 8***
e.	***19 minutes past 2***
f.	***26 minutes past 12***
g.	***8 minutes past 11***
h.	***23 minutes past 10***
2.	Use a ruler to draw hands on the clock faces to show these times:

a.	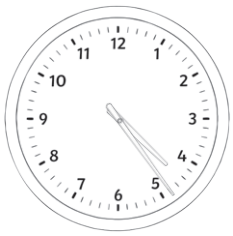	b.	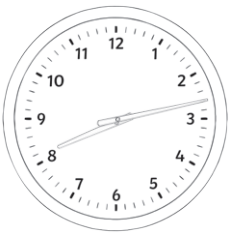
c.	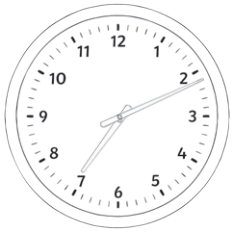	d.	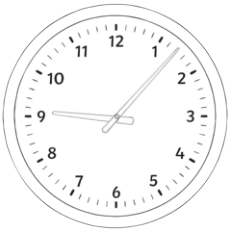

Minutes Past the Hour

I can tell and write the time in minutes past the hour.

1) Underneath each clock, write the time shown.

a)

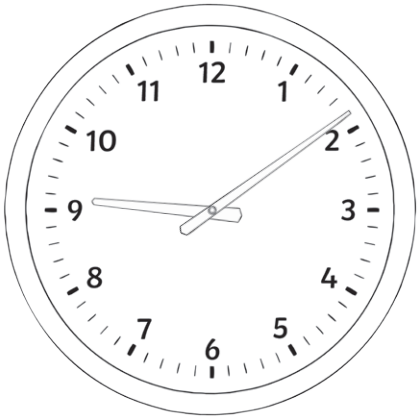

b)

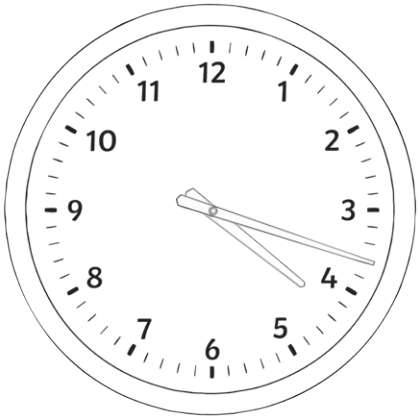

c)

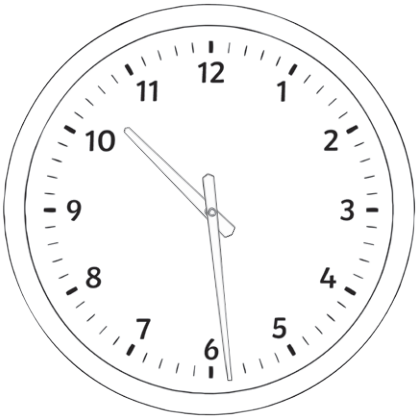

d)

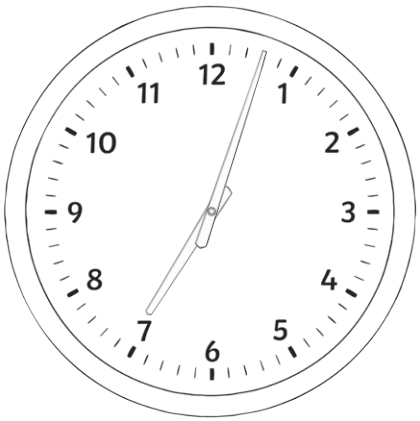

e)

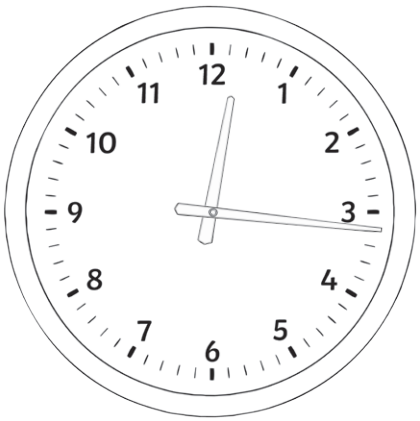

f)

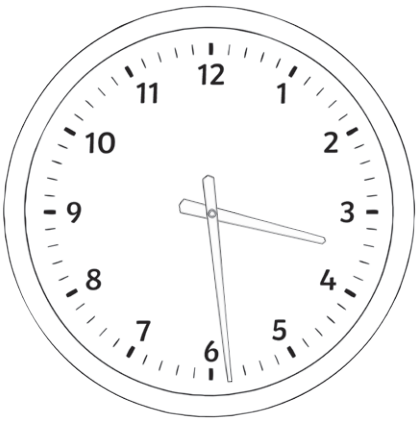

g)

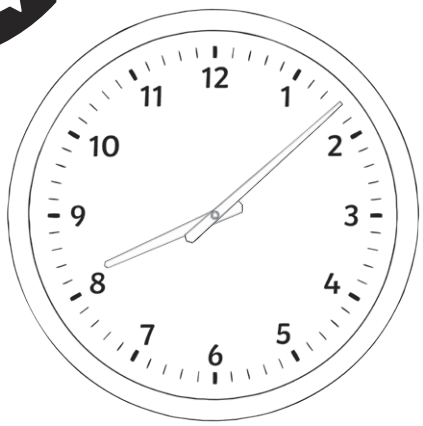

h)

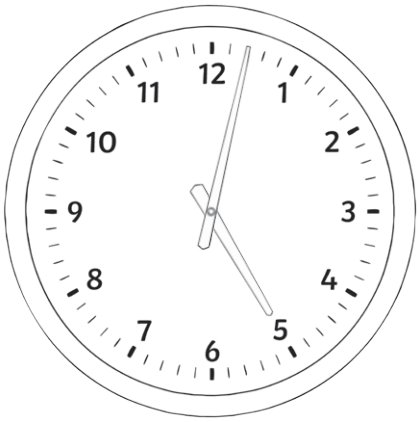

2) Use a ruler to draw hands on the clock faces to show these times:

a)

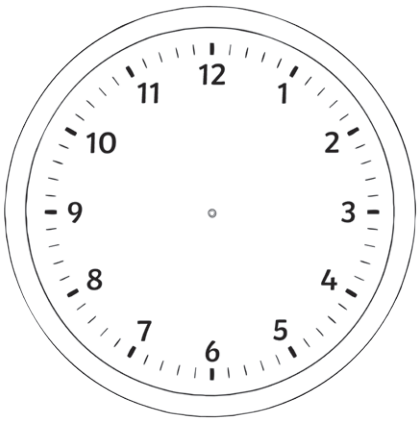

23 minutes past 6

b)

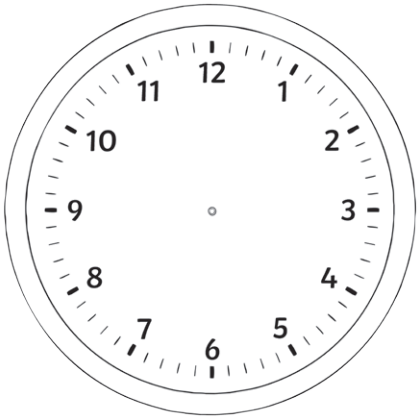

18 minutes past 3

c)

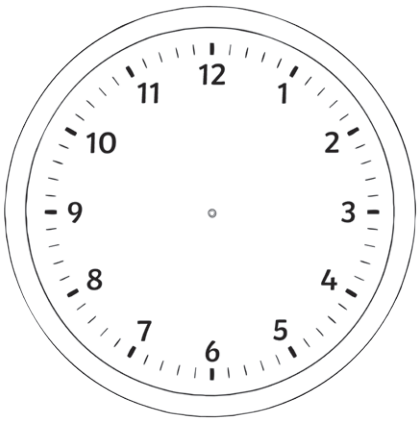

13 minutes past 4

d)

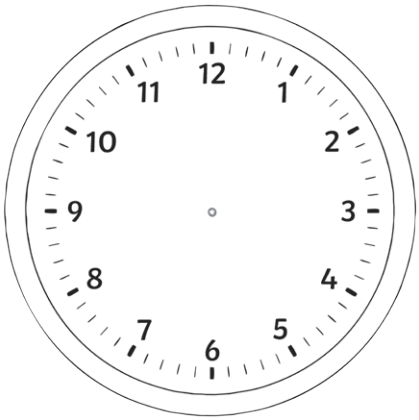

Draw the time to answer the questions.

3)

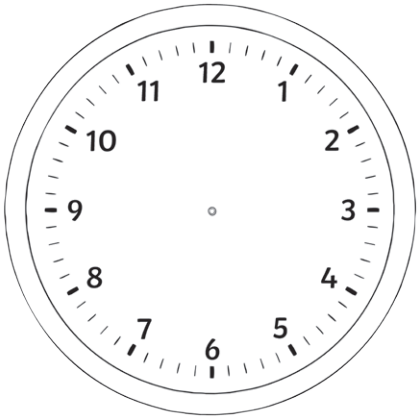

At 10 past 12, I start to eat my lunch. It takes me 9 minutes. What time do I finish eating my lunch?

4)

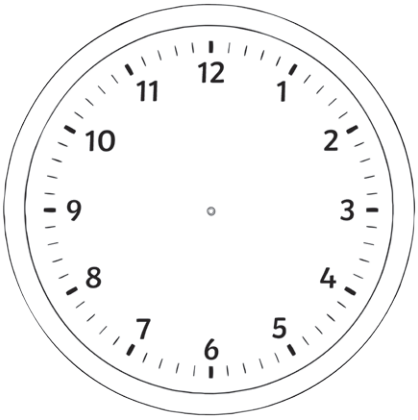

At 5 past 8, I start to write a letter. It takes me 21 minutes to write it. What time do I finish writing the letter?

5)

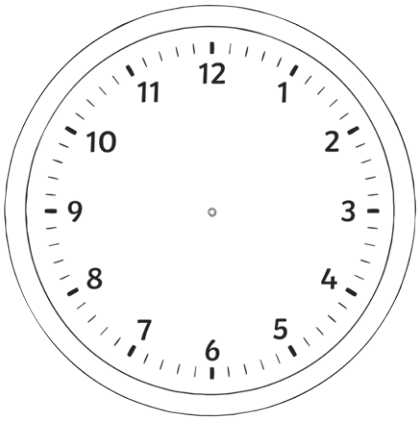

At 20 past 6, my favourite TV programme comes on TV. It lasts 9 minutes. At what time does it end?

6)

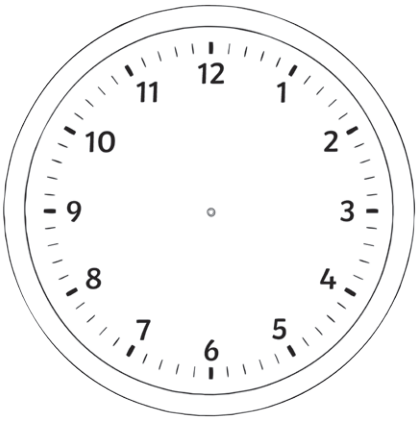

I put cakes in the oven at 5 past 1. They need to cook for 18 minutes. What time should they come out of the oven?

Minutes Past the Hour **Answers**

Question	Answer
1.	Underneath each clock, write the time shown.
a.	*9 minutes past 9*
b.	*18 minutes past 4*
c.	*29 minutes past 10*
d.	*3 minutes past 7*
e.	*16 minutes past 12*
f.	*29 minutes past 3*
g.	*8 minutes past 8*
h.	*2 minutes past 5*
2.	Use a ruler to draw hands on the clock faces to show these times:

a. 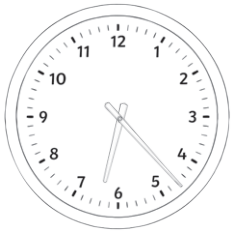	b. 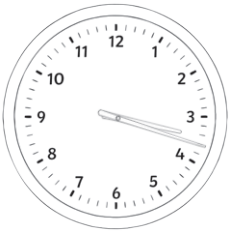
c. 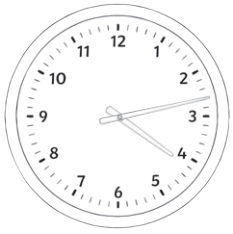	d. 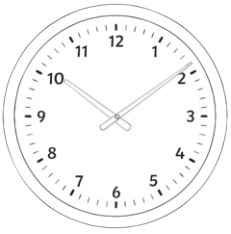

Minutes Past the Hour **Answers**

Question	Answer
3.	At 10 past 12, I start to eat my lunch. It takes me 9 minutes. What time do I finish eating my lunch?
	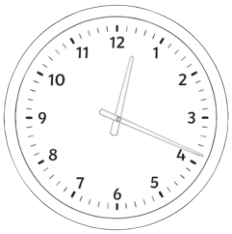
4.	At 5 past 8, I start to write a letter. It takes me 21 minutes to write it. What time do I finish writing the letter?
	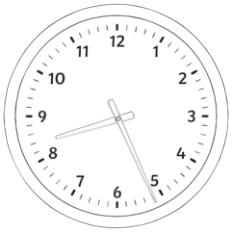
5.	At 20 past 6, my favourite TV programme comes on TV. It lasts 9 minutes. At what time does it end?
	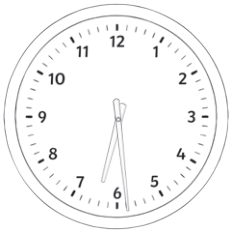
6.	I put cakes in the oven at 5 past 1. They need to cook for 18 minutes. What time should they come out of the oven?
	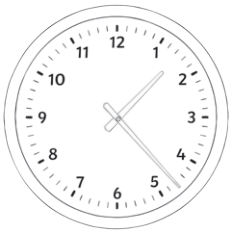